SZÖGEK

Mérd meg hány fokosak a szögek! Írd mindegyik mellé azt is, hogy milyen szög!

1.

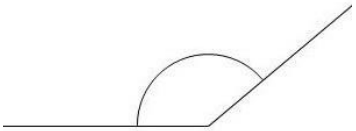

2.

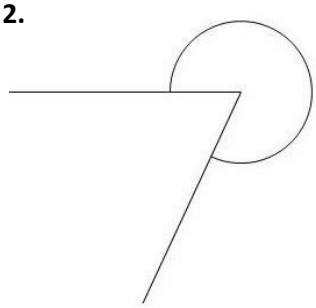

3.

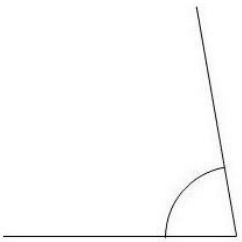

4.

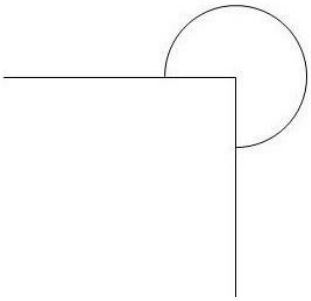

5.

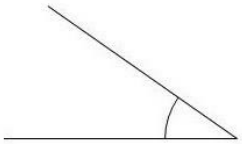

6.

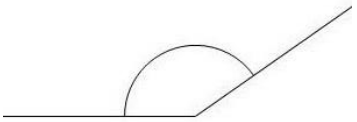

7.

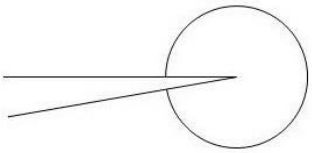

8.

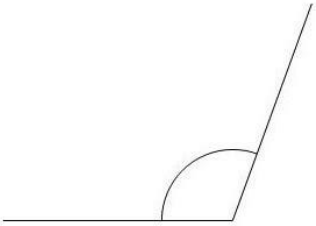

9.

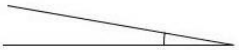

10.

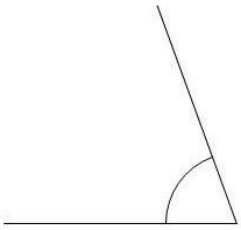

11.

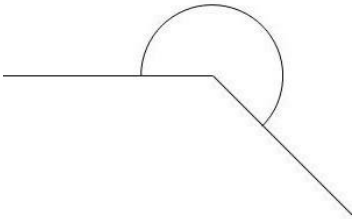

12.

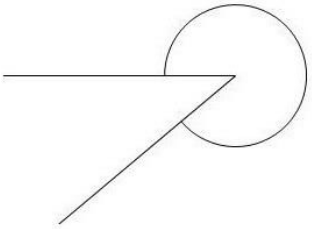

13.

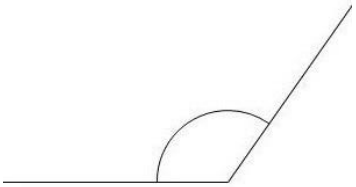

14.

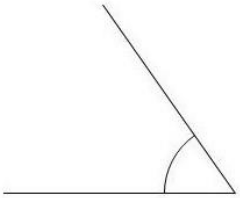

15.

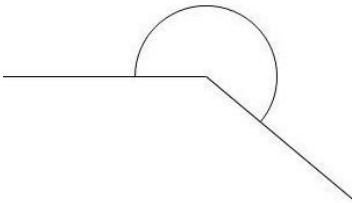